7.2 Day 2

Ex 1)

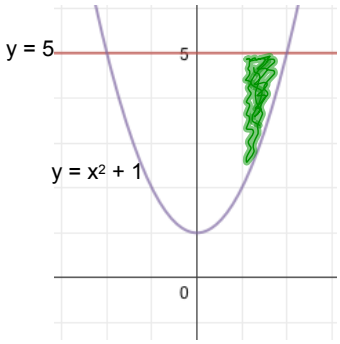

Find the shaded area.

Ex 2)

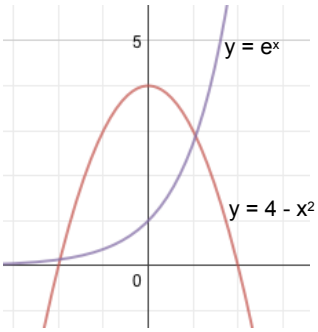

Find the area between the curves.

Ex 3)

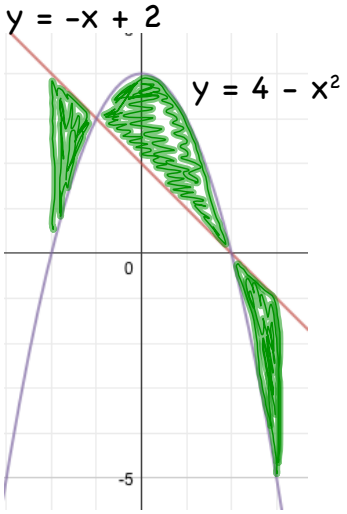

Find the total shaded area.

Ex 4)

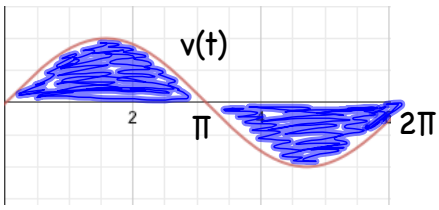

Find total shaded area.

Ex 5)

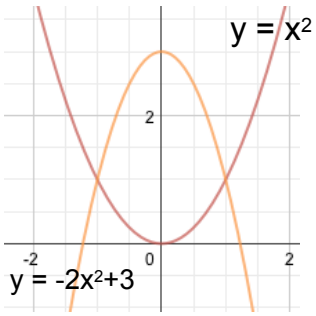

Find the area between the curves.

$x - y^2 = 0$ and $x + 2y^2 = 3$